7.

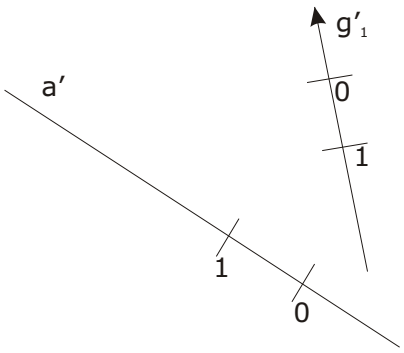

Construct the point of intersection of the given line a and plane g_1.

8.

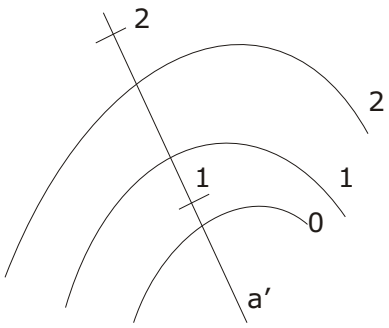

Construct the point of intersection of the given line a and the landsurface.

9.

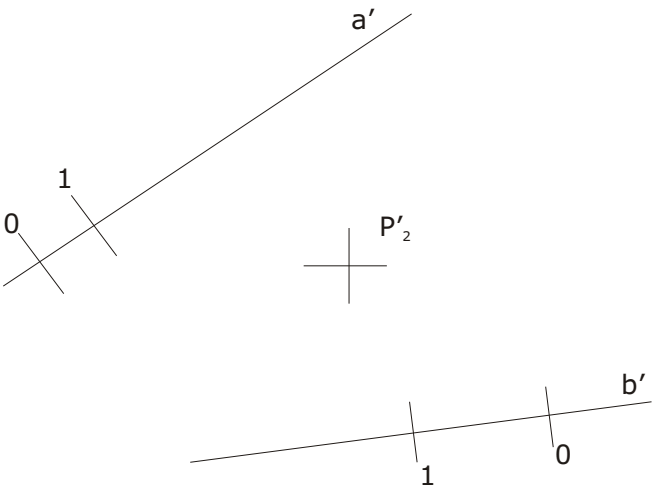

Construct the transversal of a and b skew lines trough point P.

10.

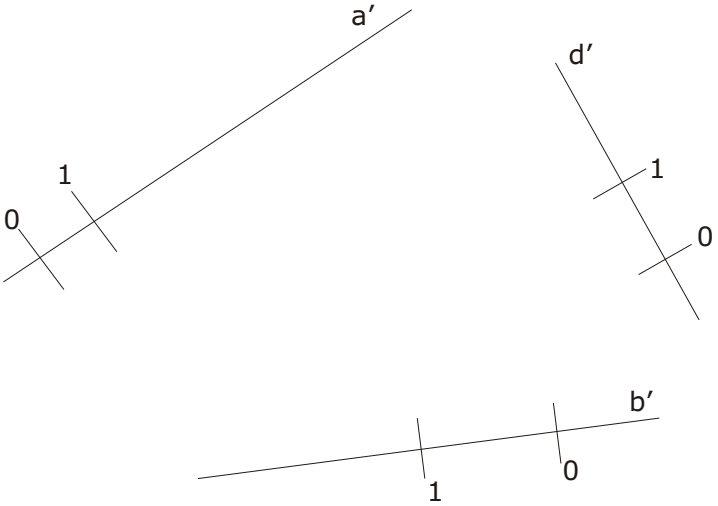

Construct the transversal of a and b skew lines parallel tho the direction d.

11.

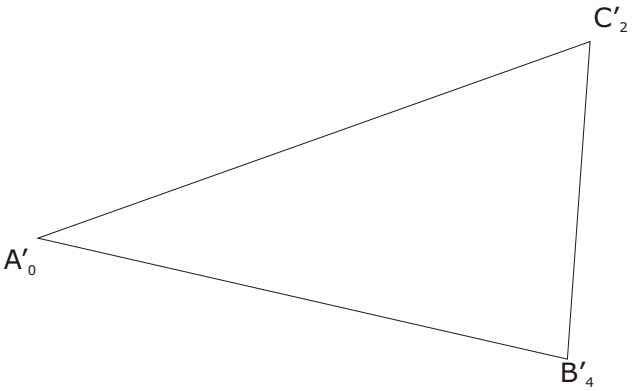

Construct the level lines of the given triangle.

12.

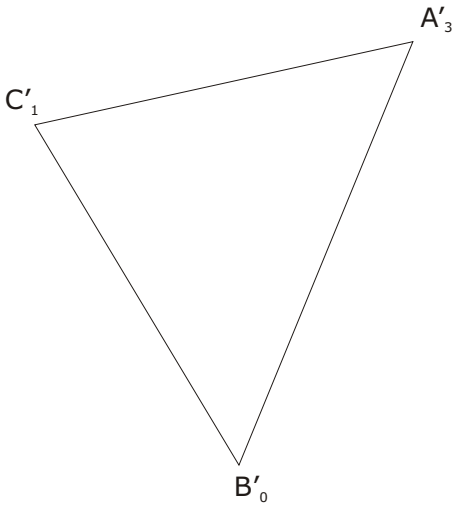

Construct the true shape of the given triangle with rotation.

S= 1:100